Turning

The main parts of the center lathe

I.

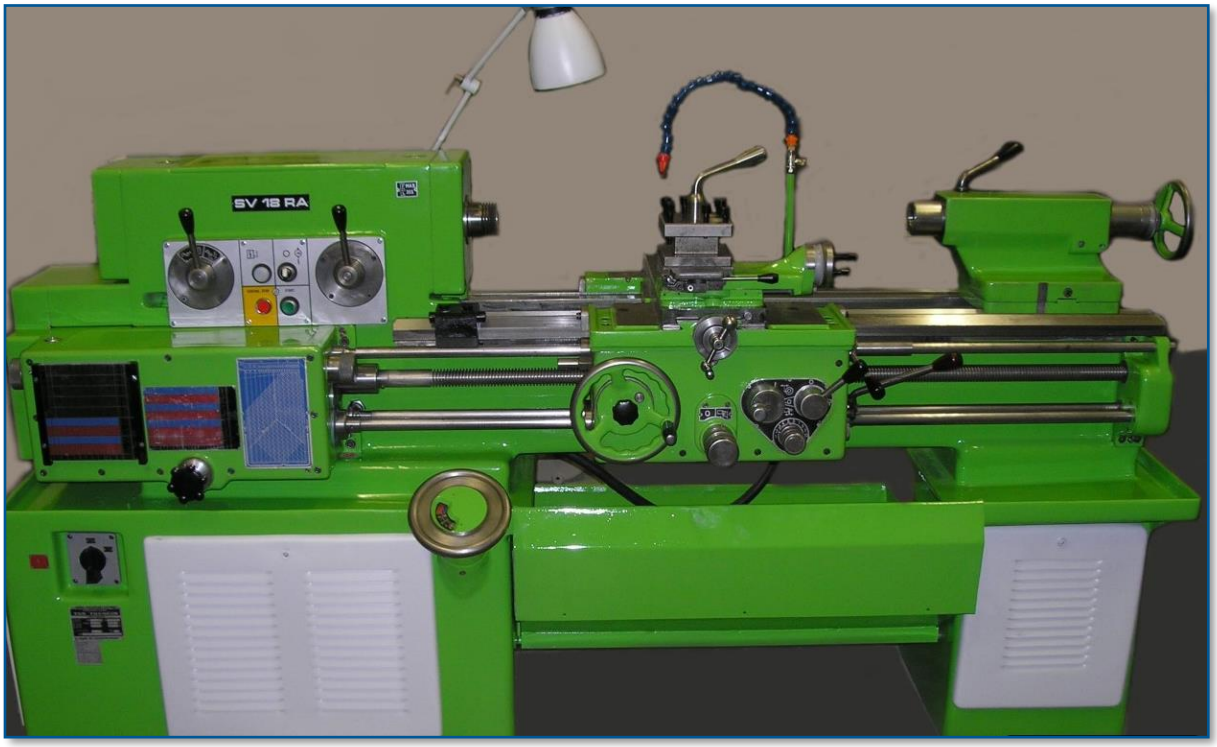

Guess, what machine tool is in the picture.

Turning

The main parts of the center lathe

II.

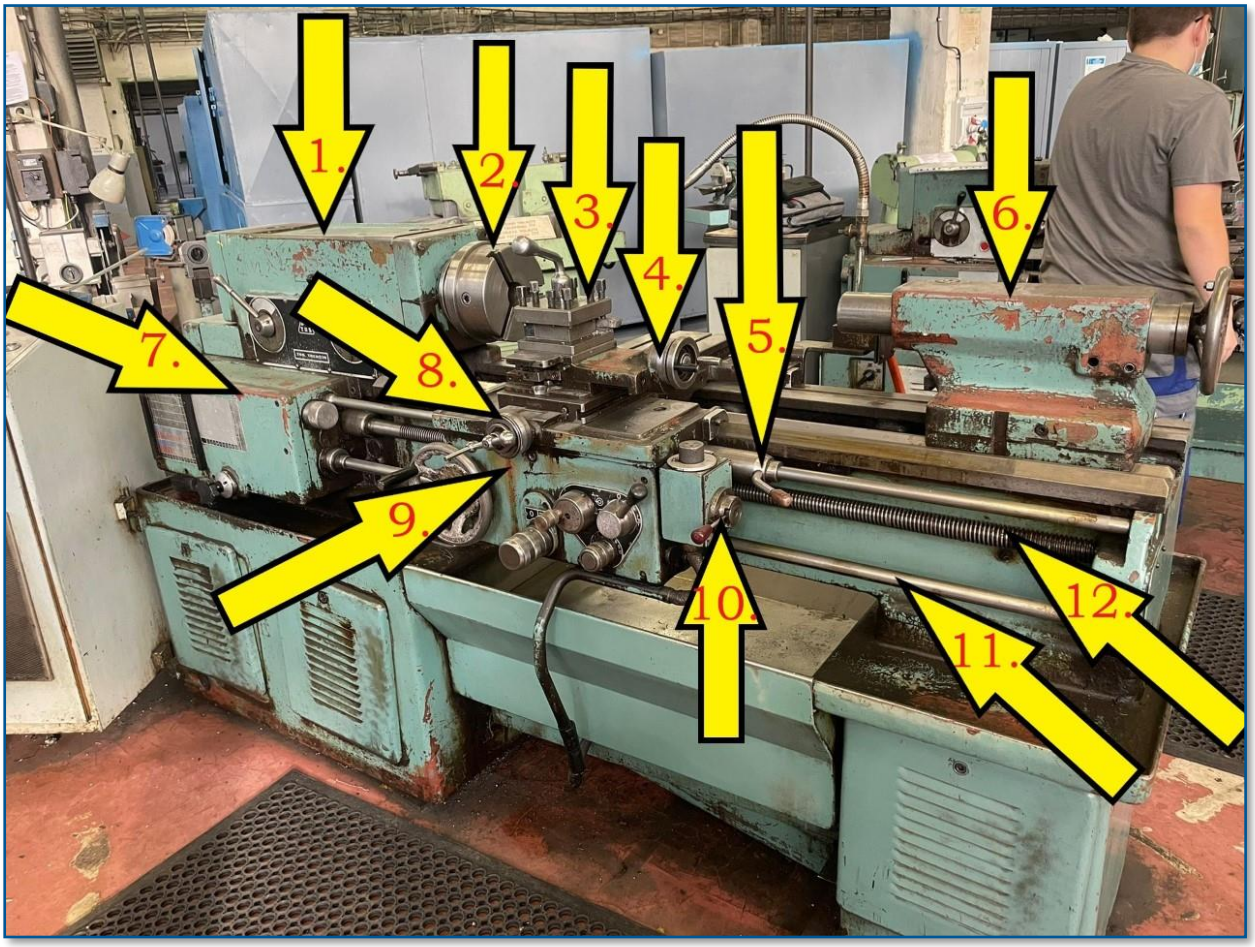

Are you familiar with some parts of this machine? Try to name the parts you already know.

1 .....

2 .....

3 .....

4 .....

5 .....

6 .....

7 .....

8 .....

9 .....

10 .....

11 .....

12 .....

Turning

The main parts of the center lathe

III.

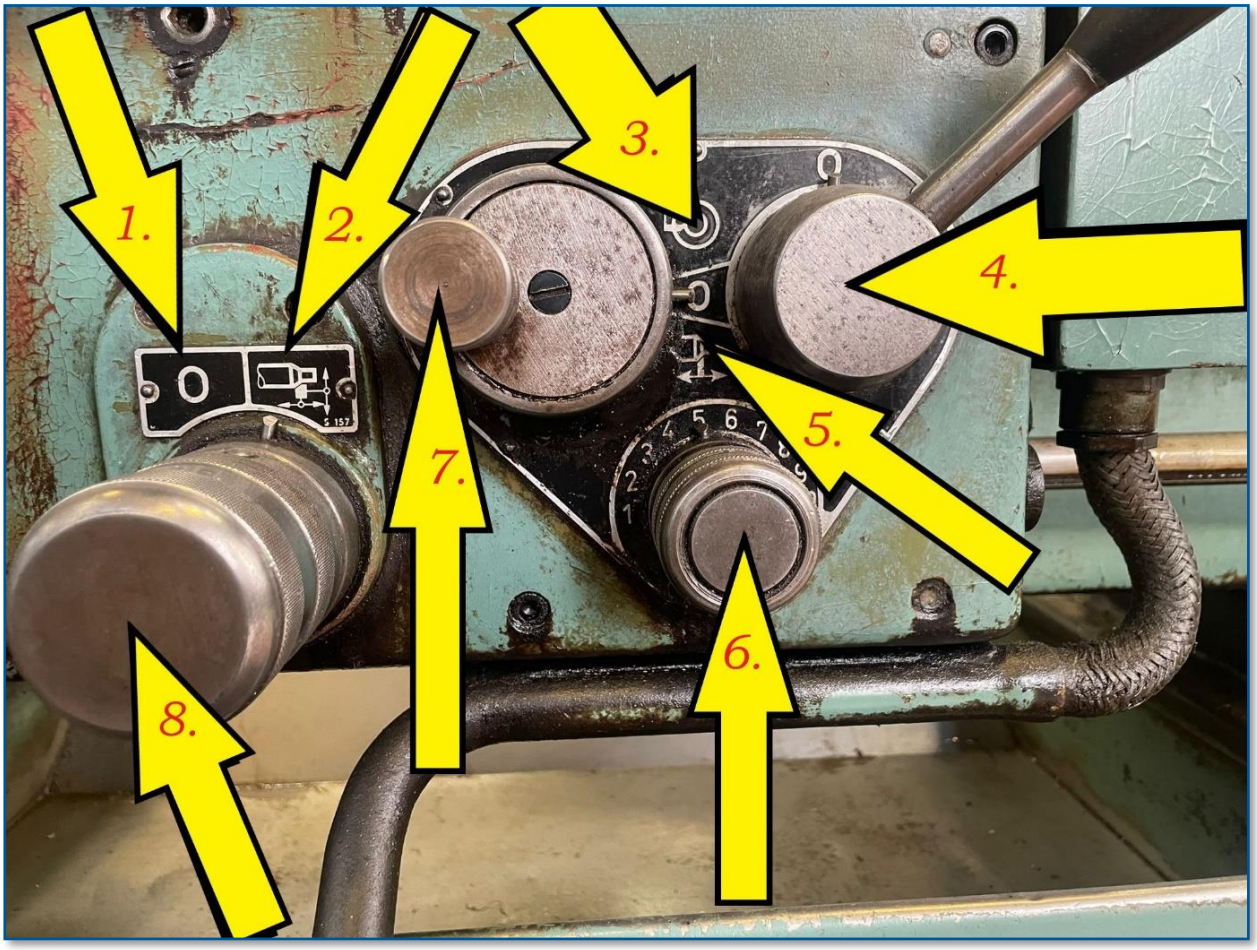

What do you think which functions are controlled by the marked controls on the lathe?

1 .....

2 .....

3 .....

4 .....

5 .....

6 .....

7 .....

8 .....

Turning

The main parts of the center lathe

IV.

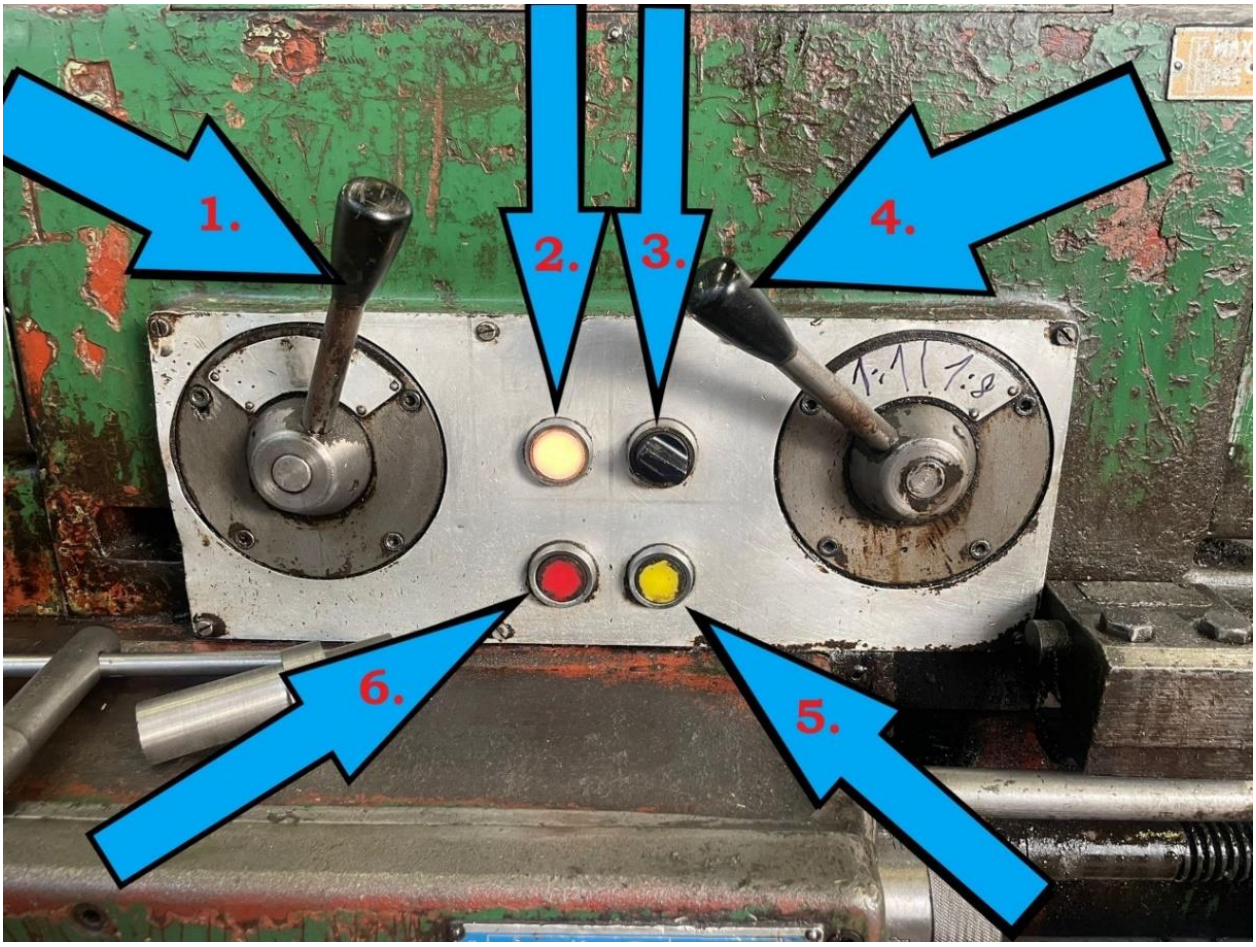

Do you know the use of the marked buttons and levers? Try to describe them.

1 .....

2 .....

3 .....

4 .....

5 .....

6 .....

Turning

The main parts of the center lathe

V. Create the correct pairs.

The spindle is ...	... part of the spindle head.
The thread at the end of the spindle ...	... allows you to clamp a turning knife.
A chuck ...	... allows you to reduce feeds.
The knife head ...	... is controlled by a switch.
When turning the threads with a knife ...	... allows you to clamp the chuck.
The lever located on the left of the headstock ...	... allows you to reduce speed.
The lever on the right of the headstock ...	... is a tool for clamping a workpiece.
Lathe cooling ...	... the screw activation lever must be in the active position.
Transverse feed is indicated by the symbol:	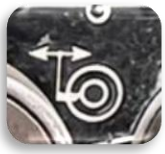
The longitudinal feed is indicated by the symbol:	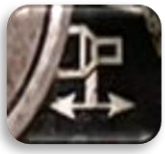

Co-funded by the Erasmus+ Programme of the European Union

VI. **Photo credits:** STEP IN partnership

VII. **Notes:**

STEP IN to the online world/virtual learning, Facilitation of access to Vocational practice through online teaching at secondary technical schools

The project is co financed by the European Union, ERASMUS+ programme.

Contract number: 2020-1-SK01-KA226-VET-094400

The European Commission's support for the production of this material does not constitute an endorsement of the contents, which reflect the views only of the authors, and the Commission cannot be held responsible for any use which may be made of the information contained therein.

STEP IN project in partnership with: