Grinding

Grinding of cylindrical surfaces

I.

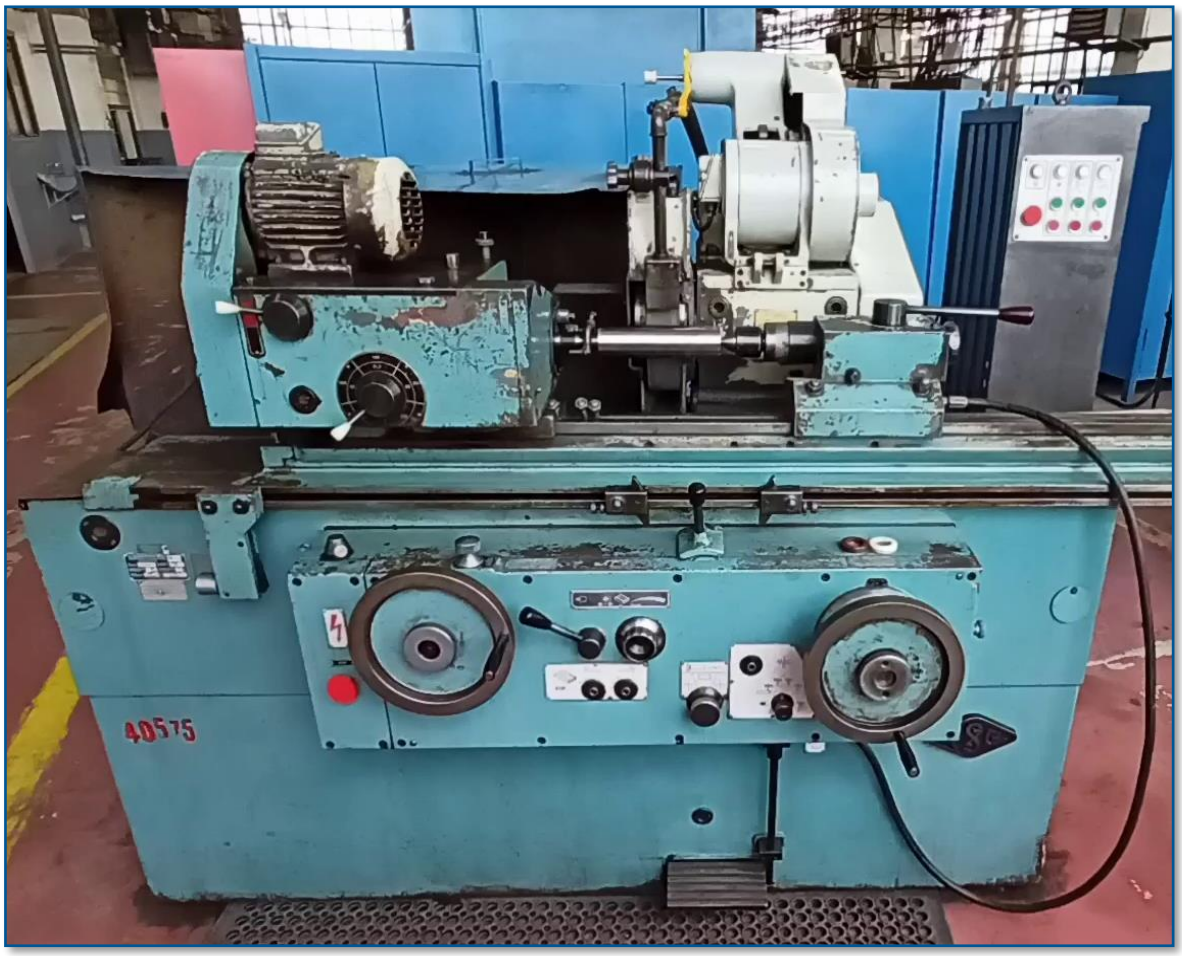

Name the machine tool in the picture.

II.

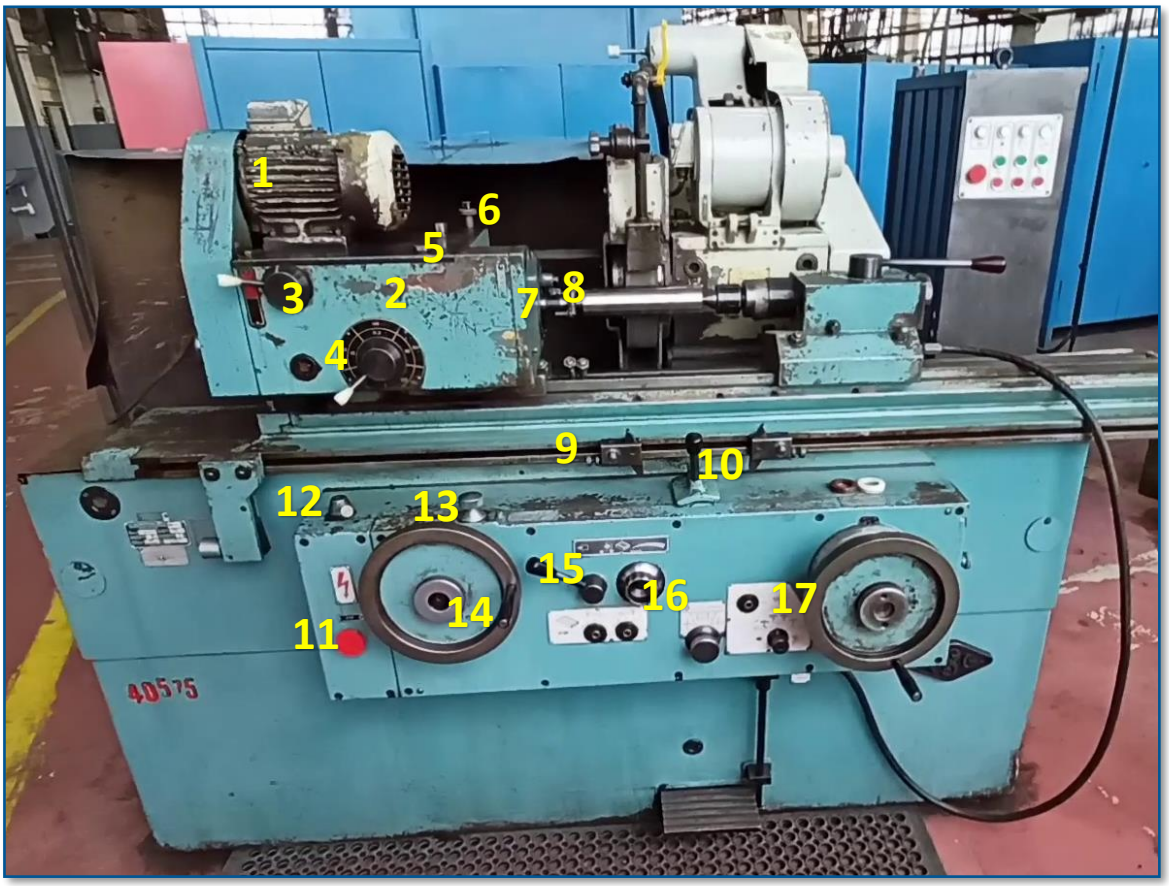

Name the parts of the grinder.

- [ ] Locking screw
- [ ] Spindle with fixed point
- [ ] Electric motor
- [ ] Longitudinal shift lever
- [ ] Setting the automatic feed of the grinding wheel
- [ ] Manual micro-advance of the longitudinal table
- [ ] Adjustable stops
- [ ] Locking the headstock in the zero position
- [ ] Longitudinal feed speed control
- [ ] Working headstock
- [ ] Machine feed switch
- [ ] Drifting thumb
- [ ] Crank for moving the longitudinal table
- [ ] Selection of revolutions
- [ ] Speed reduction
- [ ] Central stop
- [ ] Manual control of the working headstock

III.

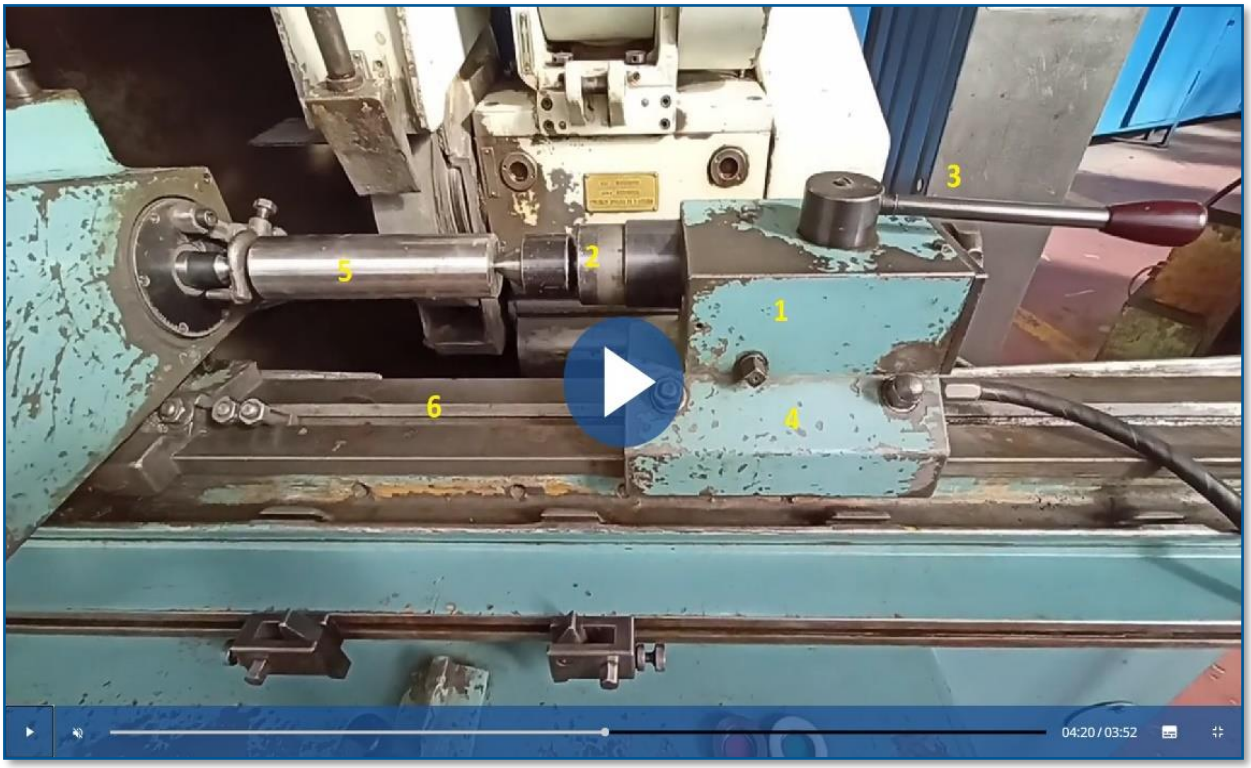

Name the marked parts.

- [ ] tailstock
- [ ] tailstock sleve with controlling lever
- [ ] tailstock securing screws
- [ ] workpiece clamped between the spikes
- [ ] longitudinal table
- [ ] tailstock sleeve with a rotating tip

Grinding

Grinding of cylindrical surfaces

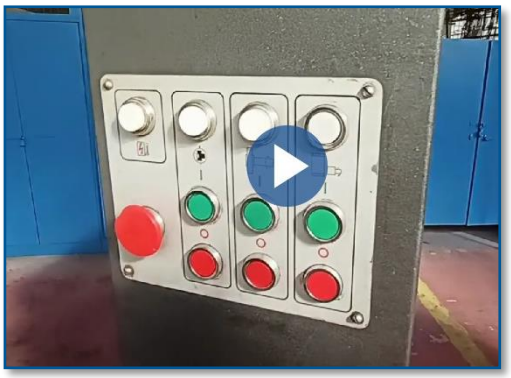

IV. Assess the correctness of the statements in relation to the picture.

The white buttons are called indicator lights.	TRUE / FALSE
The green buttons are for start.	TRUE / FALSE
Red buttons are warning.	TRUE / FALSE
The big red button turns off all devices.	TRUE / FALSE
The white button 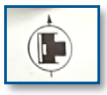 does not signal a problem with the hydraulics.	TRUE / FALSE

V. Make the correct pairs.

The minimum revolutions on the described grinder	... for the maximum offset of the longitudinal table of the grinder.
The magnetic drum is used to	... into the quill of the tailstock.
The sludge separator ensures	... collect chips.
The maximum revolutions on the described grinder ...	... by (0 – 45)°.
The rotating tip is clamped	... are 31.7 min-1 for the working headstock.
The working vise can be tilted	... by (0 – 35)°.
(0-5)° is the value	... are 710 min-1 for the working headstock.
The grinding headstock can be tilted	... the cleanliness of the cooling liquid.
The feed of the disk into the shot has an accuracy of	... 0.1 mm (corresponds to one division on the vernier).

VI. **Photo credits:** STEP IN partnership

VII. **Notes:**

STEP IN to the online world/virtual learning, Facilitation of access to Vocational practice through online teaching at secondary technical schools

The project is co-financed by the European Union, ERASMUS+ programme.

Contract number: 2020-1-SK01-KA226-VET-094400

The European Commission's support for the production of this material does not constitute an endorsement of the contents, which reflect the views only of the authors, and the Commission cannot be held responsible for any use which may be made of the information contained therein.

STEP IN project in partnership with: